A.

Draw the shapes in your excersise book and shade the fraction.

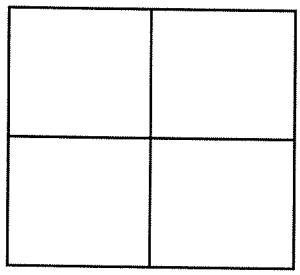

$\frac{1}{2}$

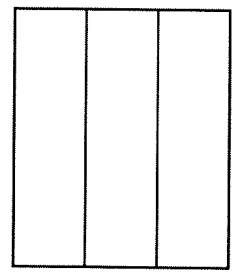

$\frac{1}{3}$

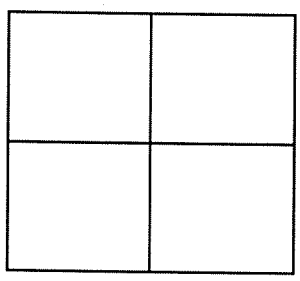

$\frac{3}{4}$

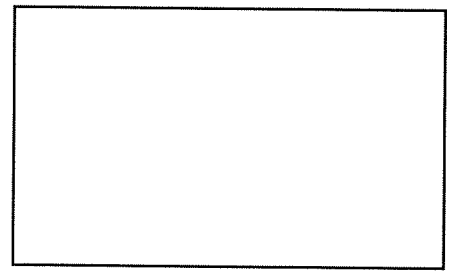

$\frac{1}{2}$

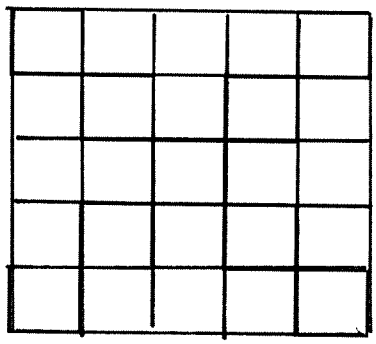

$\frac{1}{2}$

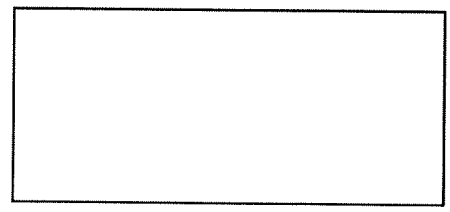

$\frac{3}{4}$

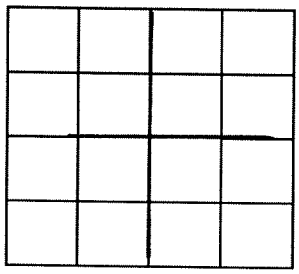

$\frac{1}{4}$

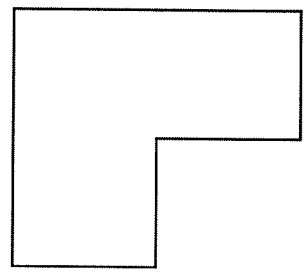

$\frac{1}{3}$

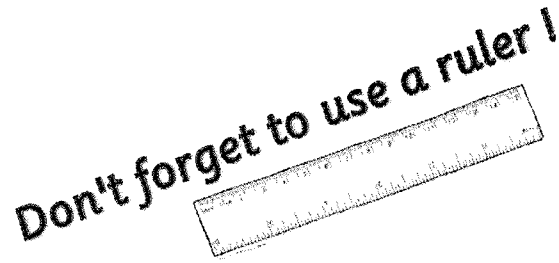

B. Fraction / Number	$\frac{1}{2}$	$\frac{1}{4}$	$\frac{3}{4}$
4			
8			
12			
16			
20			
24			